Le nombre du jour

lundi mardi mercredi jeudi vendredi

109

cent-neuf

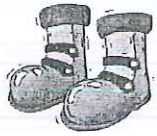

pair

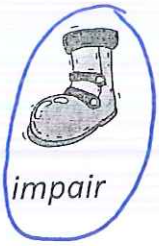

impair

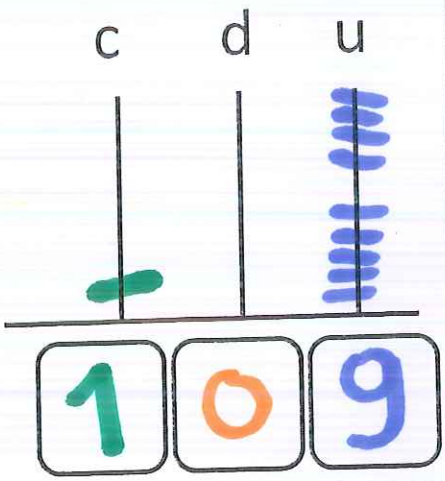

Le nombre du jour

lundi mardi mercredi jeudi vendredi

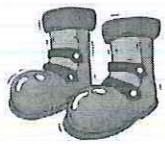

pair

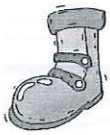

impair

c d u

Le nombre du jour

lundi mardi mercredi jeudi vendredi

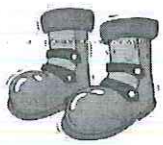

pair

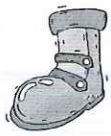

impair

c d u

Le nombre du jour

lundi mardi mercredi jeudi vendredi

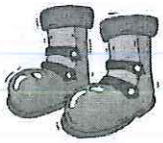

pair

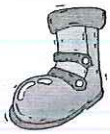

impair

c d u

Cette semaine

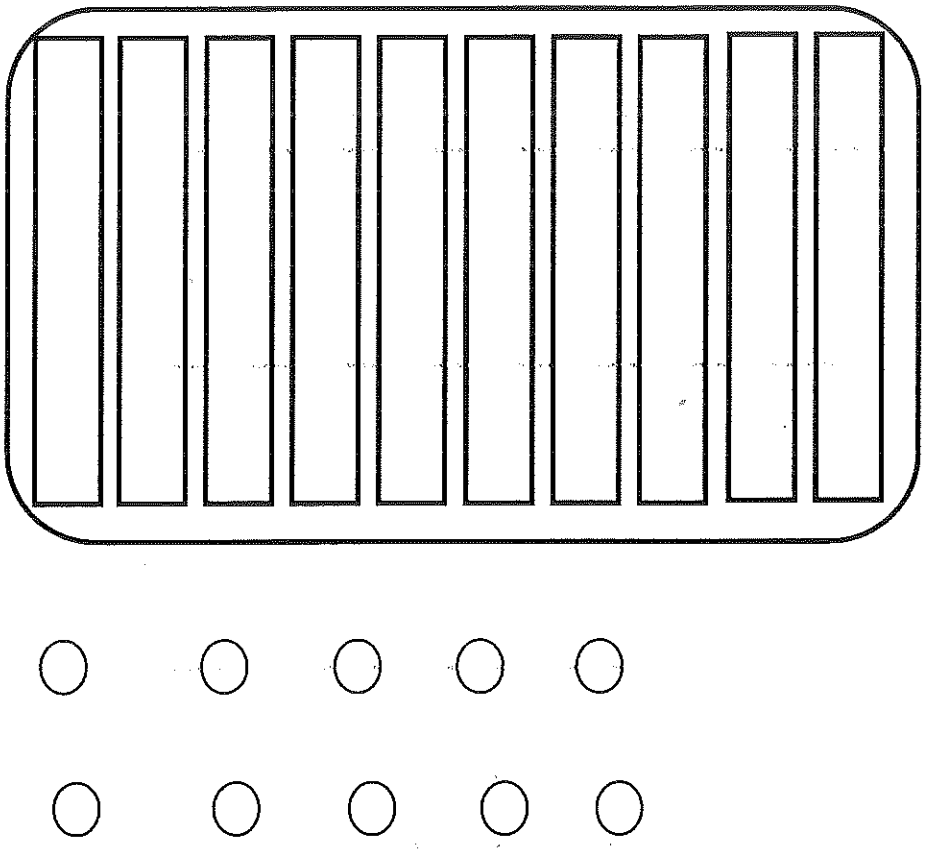

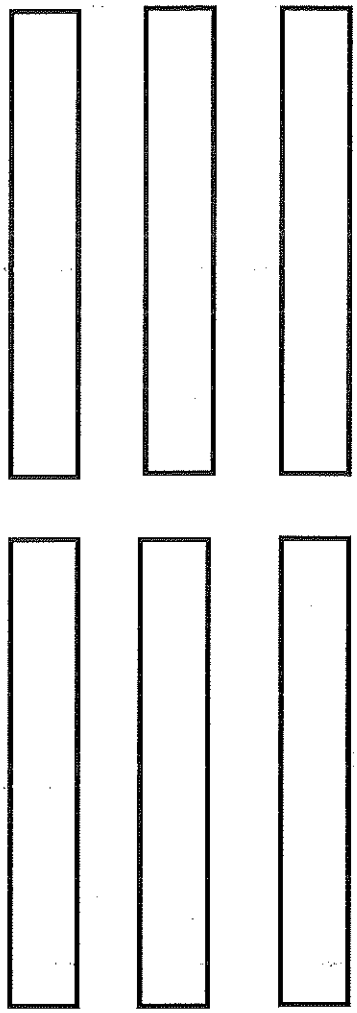

« Chaque jour compte » le matériel à manipuler

À imprimer sur du papier épais si possible

Colorier la valise en vert d'un côté et les boites à l'intérieur en orange.

Colorier les boîtes de 10 en orange et les découper.

Colorier les jetons en bleu (ou prendre des bouchons de bouteille)

Tout découper et mettre dans une petite boîte

Prénom : ..... Date : .....

Séance 73 Les nombres de 20 à 40

1

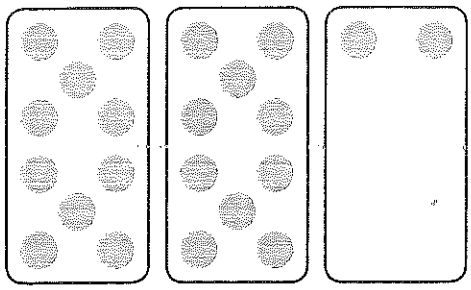

Observe l'exemple puis complète.

Exemple

22

vingt-deux

a)

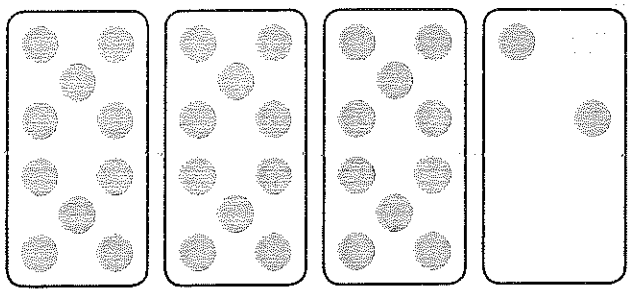

b)

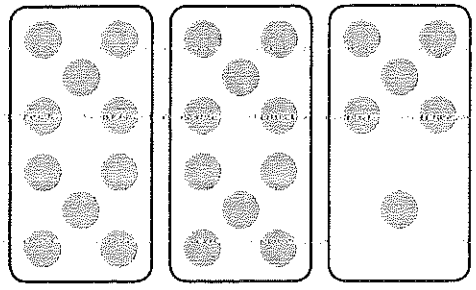

c)

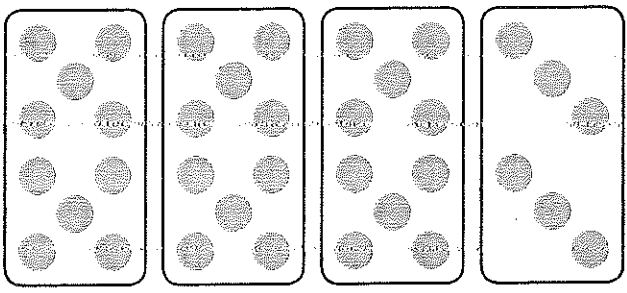

d)

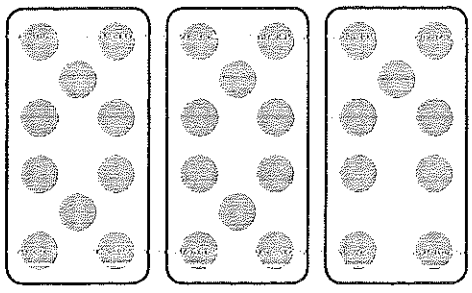

e)

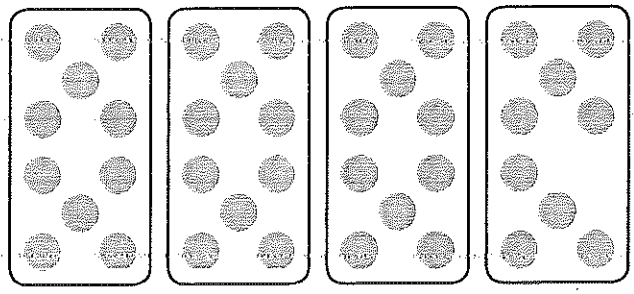

2 Quel nombre vaut 1 de plus que 39 ? ☐

© Le Livre de l'élève Scolar 2019

Prénom : ..... Date : .....

3 Complète les familles de nombres.

a)

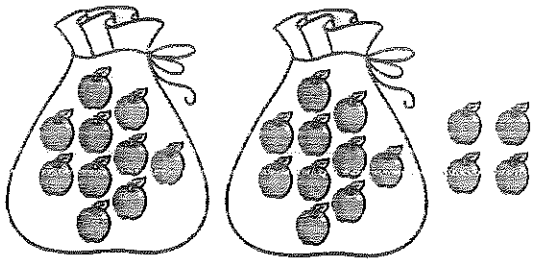

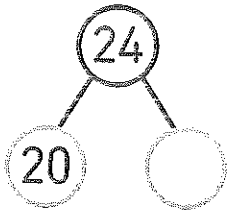

b)

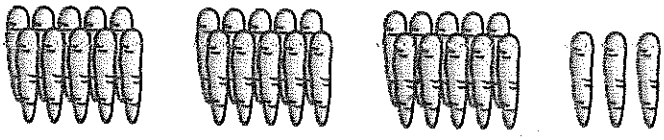

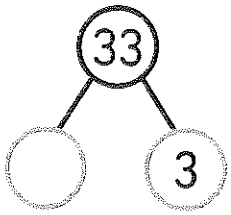

c)

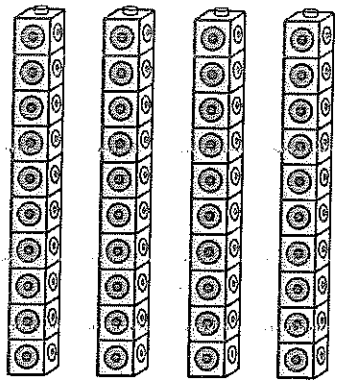

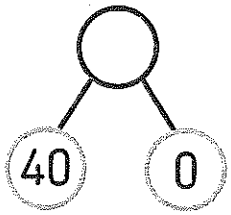

4 Relie.

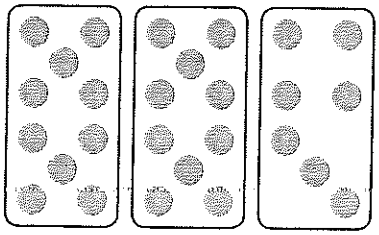

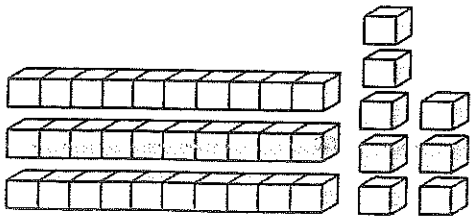

28

trente-sept

8 et 30

20 et 8

37

vingt-sept

Prénom : ..... Date : .....

Séance 74 Les nombres de 40 à 69

1 Observe l'exemple puis complète.

Exemple

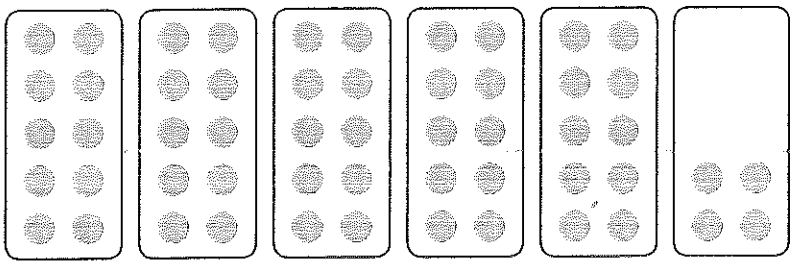

54

cinquante-quatre

a)

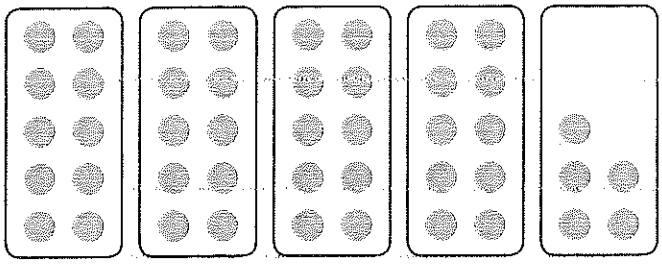

b)

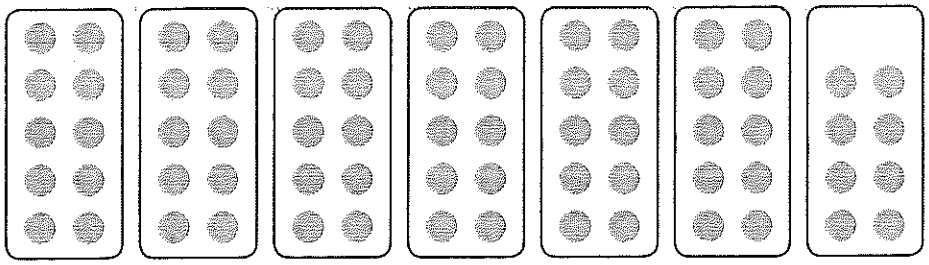

c)

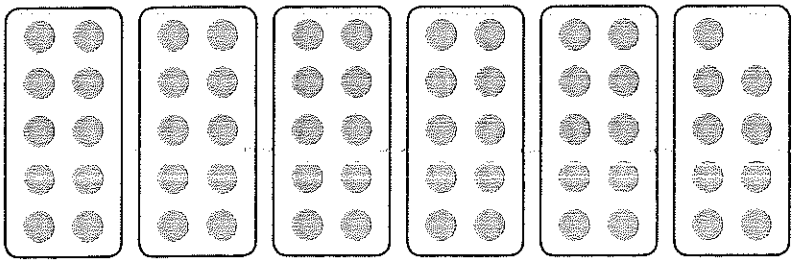

2 a) Quel nombre vaut 1 de plus que 59 ?

b) Quel nombre vaut 1 de moins que 50 ?

© La Librairie des Écoles 2019

Prénom : ..... Date : .....

3 Complète les familles de nombres.

a)

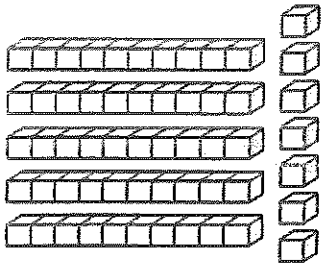

50 7

b)

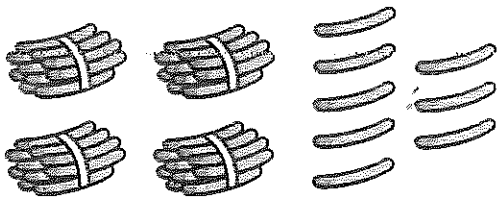

40

48

c)

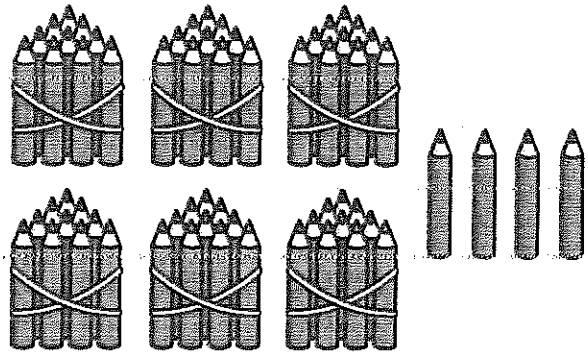

4

64

4 Relie.

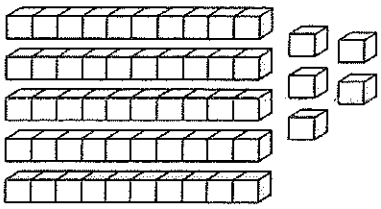

41

7 et 40

1 de plus que 59

soixante

47

1 de plus que 40

55

© La Librairie des Écoles 2019

Exercice 11

1

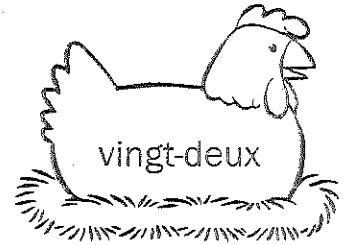

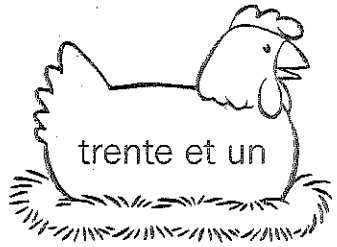

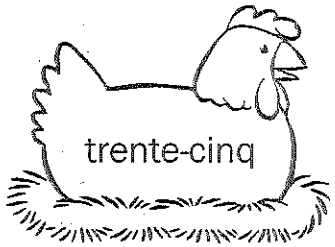

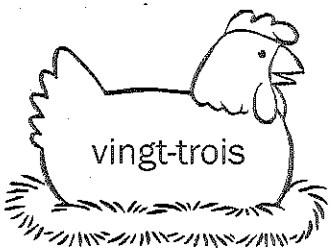

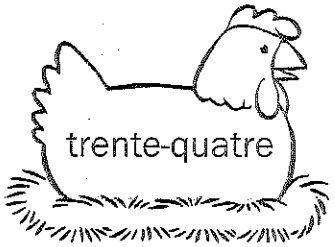

Reliez chaque poule à son œuf.

31

22

23

34

35

26

37

38

29

40

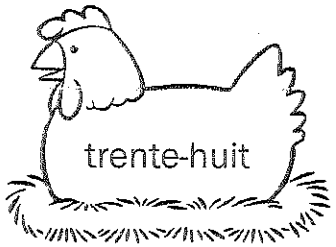

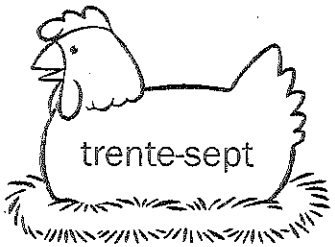

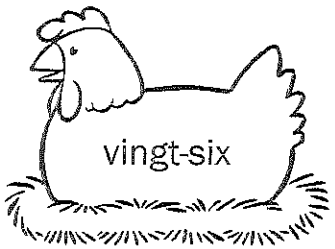

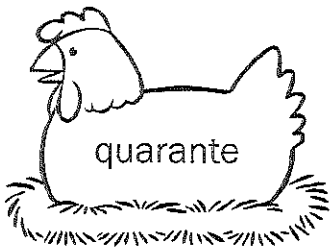

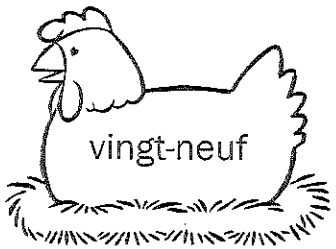

2

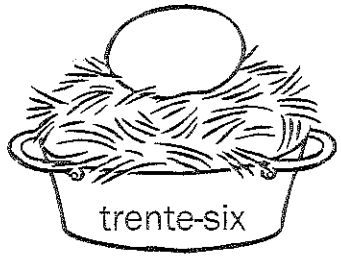

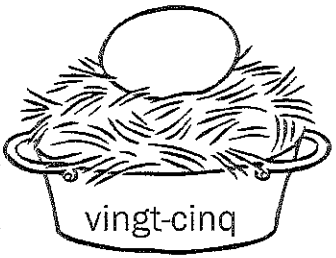

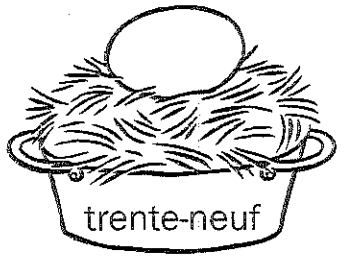

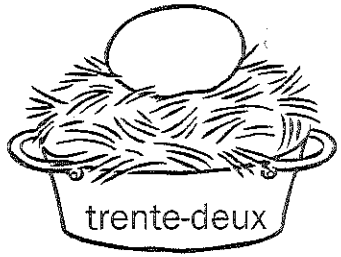

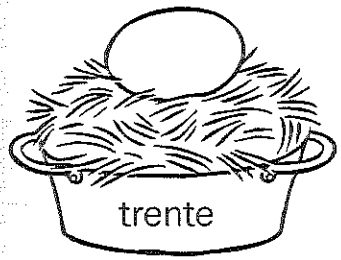

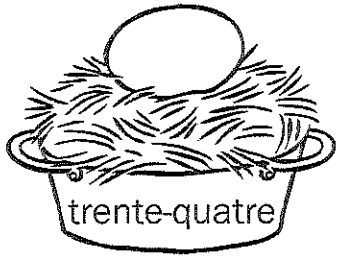

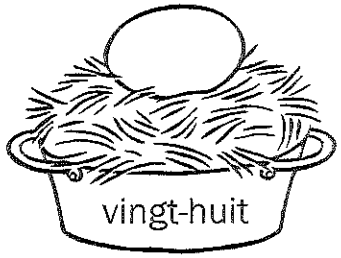

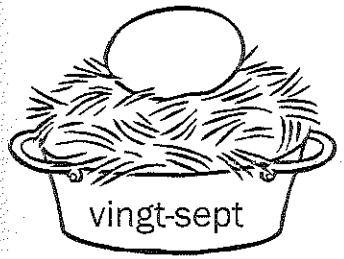

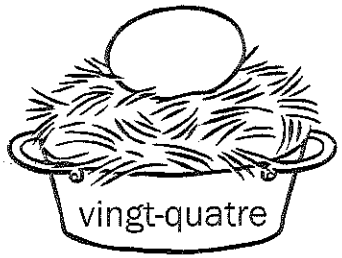

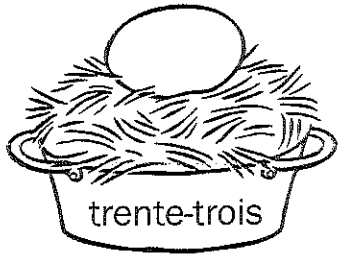

Écrivez le numéro du nid sur chaque œuf.

Prénom : ..... Date : .....

Séance 50 Comparons et ordonnons trois nombres ou plus

1 Entoure le plus grand nombre.

a)

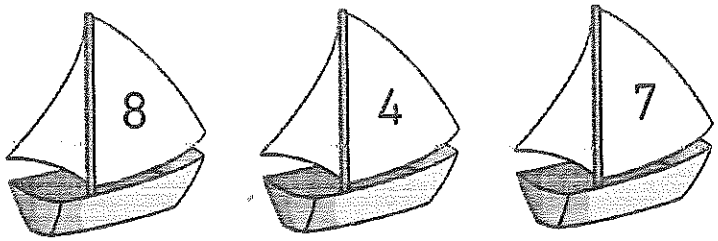

b)

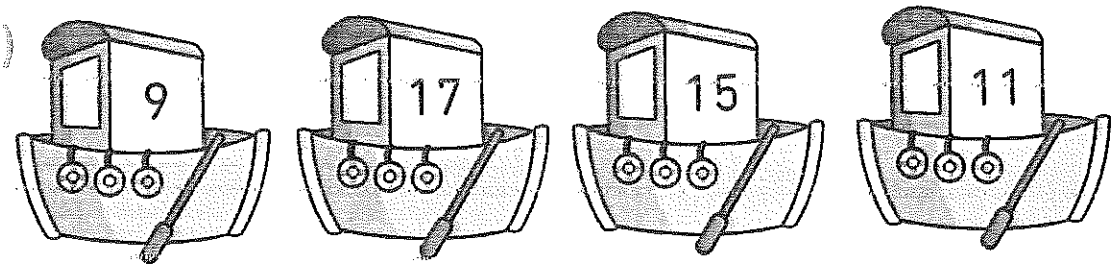

2 Entoure le plus petit nombre.

a)

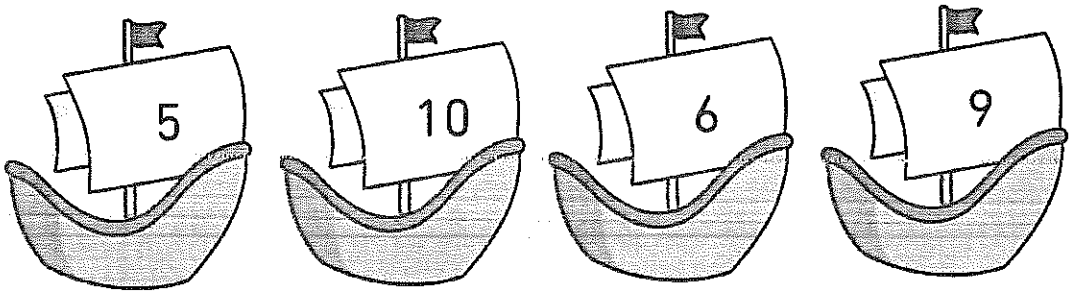

b)

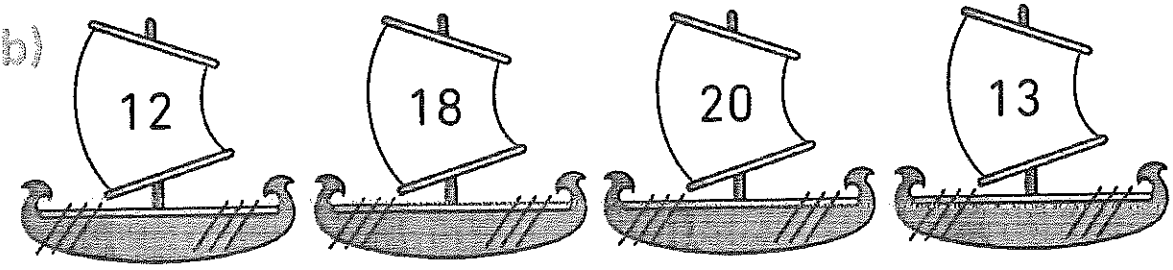

Prénom : ..... Date : .....

3 Recopie les nombres dans les rectangles en les ordonnant du plus petit au plus grand.

a)

9 12 5 17

[ ] → [ ] → [ ] → [ ]

b)

8 19 13 6

[ ] → [ ] → [ ] → [ ]

c)

11 15 20 8

[ ] → [ ] → [ ] → [ ]

d)

14 7 18 10

[ ] → [ ] → [ ] → [ ]

3

5 violet	7 orange	6 rouge	8 bleu

3+4	5+2	0+6	3+1	3+2	4+3	1+6
2+2	7+0	4+4	2+6	1+4	7+2	0+7
2+4	1+6	5+5	7+1	2+4	3+3	2+5
3+3	5+0	1+4	3+5	4+0	1+5	2+3
1+5	6+3	3+2	3+4	6+1	6+0	1+1
8+0	6+2	4+1	2+8	5+2	7+1	3+5
6+5	5+3	2+4	0+6	7+0	6+4	2+6
0+5	1+7	3+6	3+3	2+3	5+0	4+4
4+1	4+3	6+1	5+1	9+0	4+1	2+5

Prénom : ..... Date : .....

Repérage sur quadrillage (1)

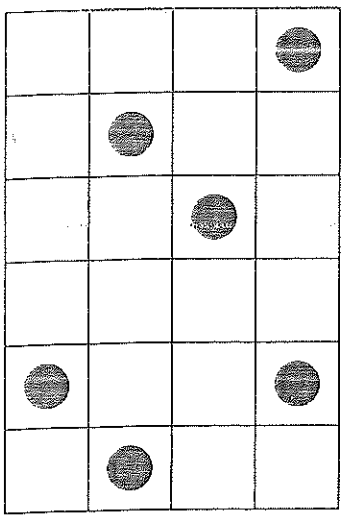

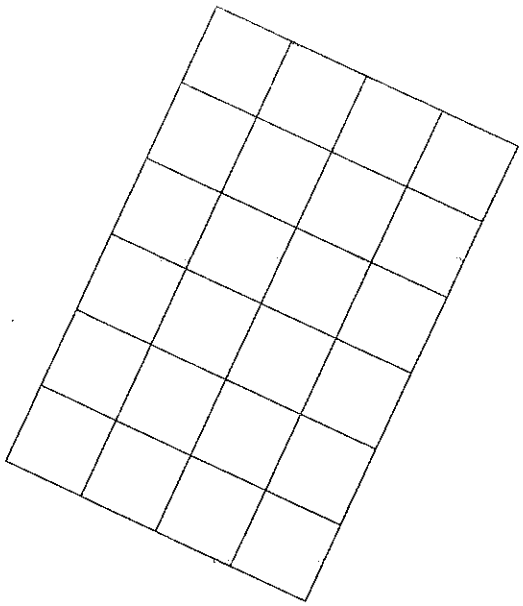

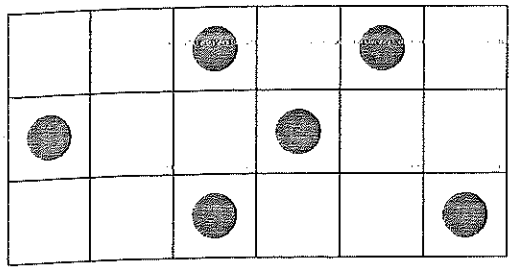

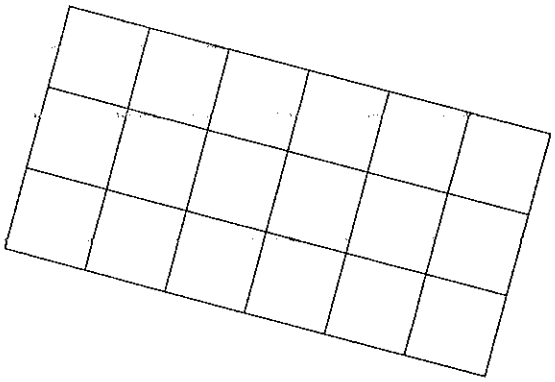

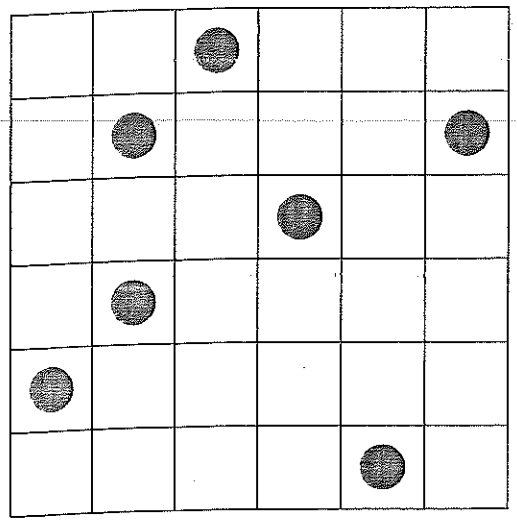

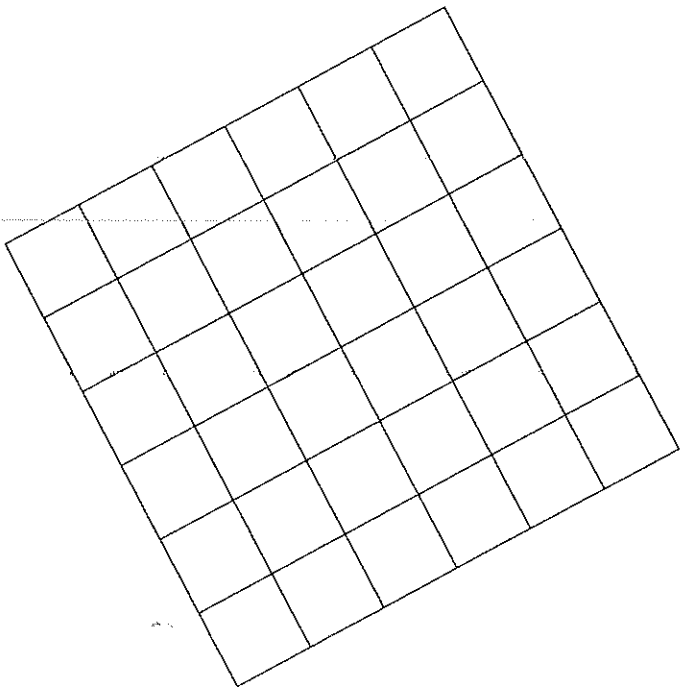

Indique par une croix l'emplacement des points.

© J'apprends les maths CP, Retz, 2011

À partir de la séquence 56 .

Prénom : ..... Date : .....

Repérage sur quadrillage (2)

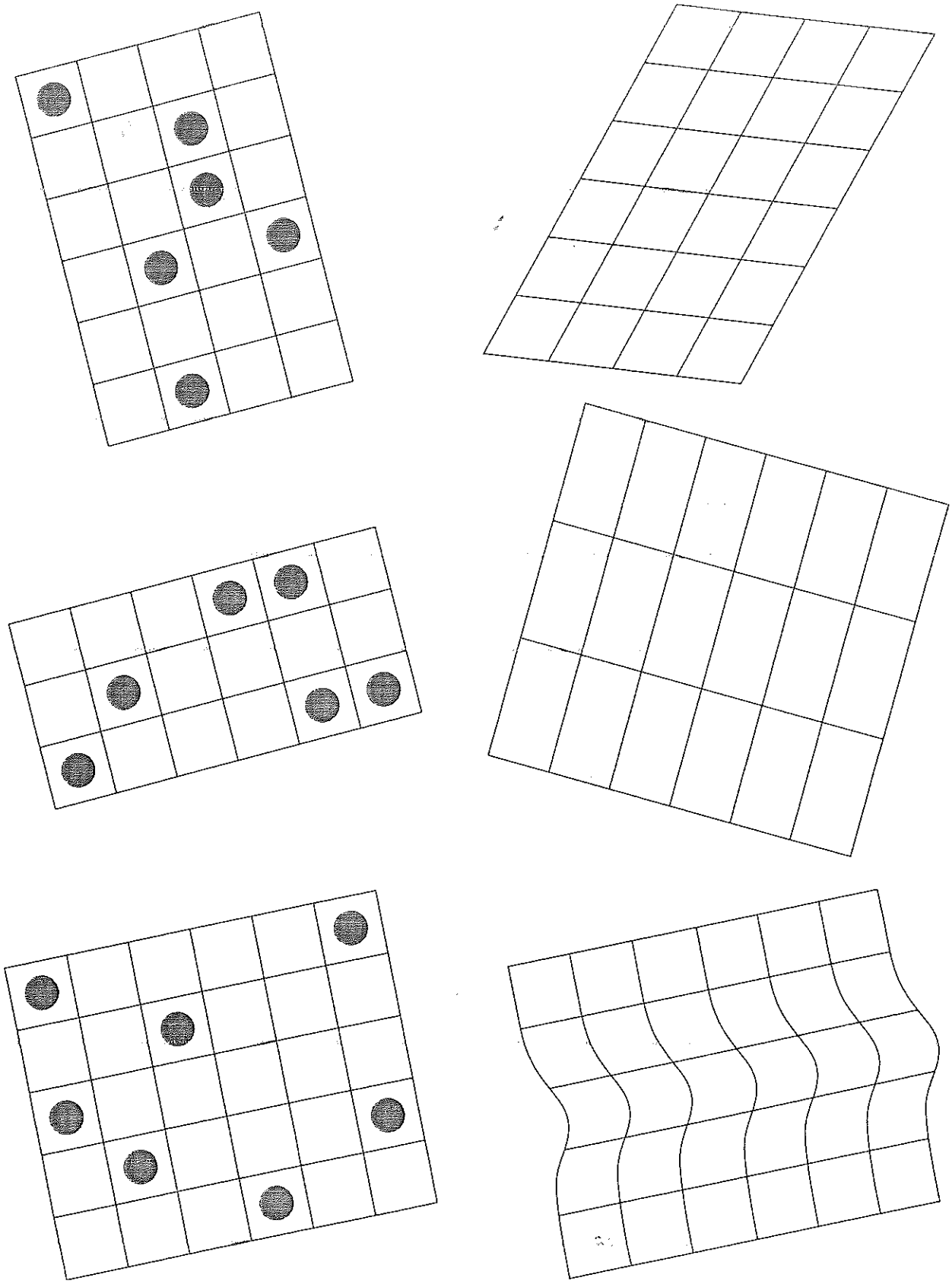

Indique par une croix l'emplacement des points.

© J'apprends les maths CP, Retz, 2011