Prénom : ..... Date : .....

Séance 82 Divisons par 4

1 Écris les nombres manquants.

a)

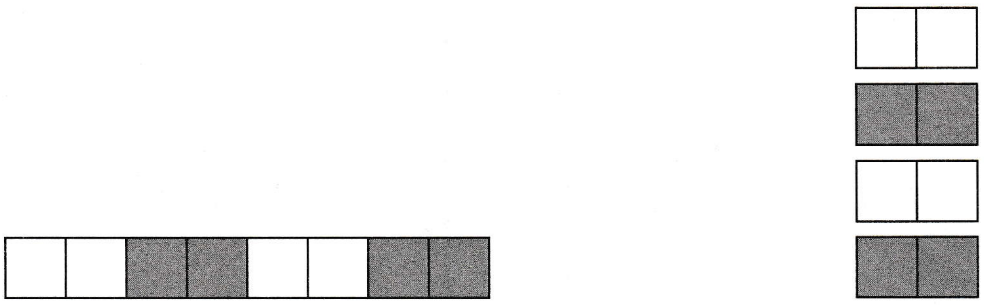

4 × ☐ = 8

8 ÷ 4 = ☐

b)

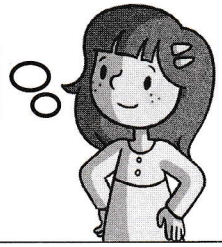

12 ÷ 4 = ☐

4 × ☐ = 12

c)

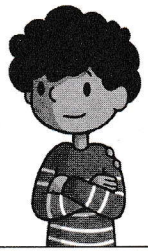

24 ÷ 4 = ☐

4 × ☐ = 24

d)

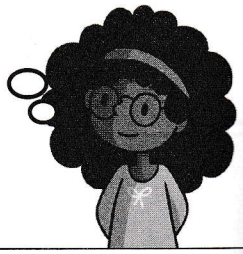

28 ÷ 4 = ☐

4 × ☐ = 28

e)

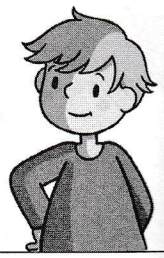

36 ÷ 4 = ☐

4 × ☐ = 36