Prénom : ..... Date : .....

2 Complète.

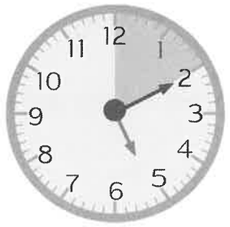

Il est ☐ h ☐.

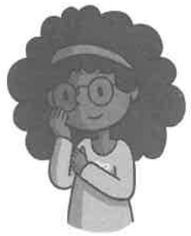

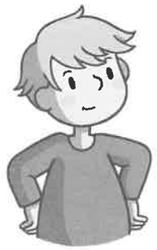

Il est ☐ h ☐.

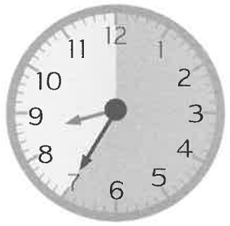

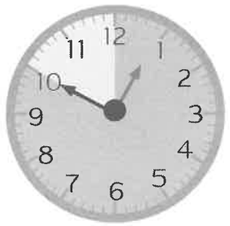

Il est ☐ h ☐.

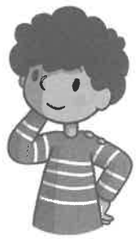

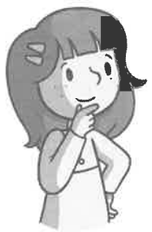

Il est ☐ h ☐.

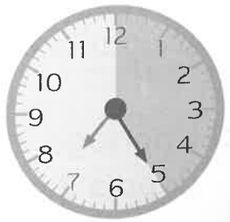

© La Librairie des Écoles 2017

Prénom : ..... Date : .....

3 Relie chaque horloge à l'heure correspondante.

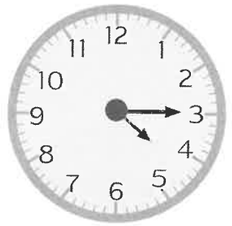

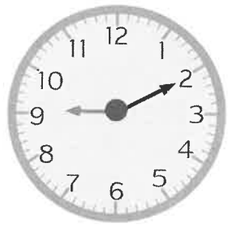

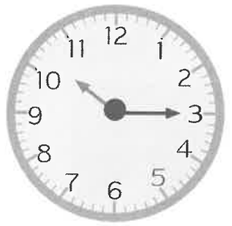

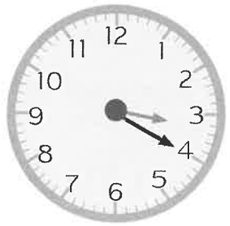

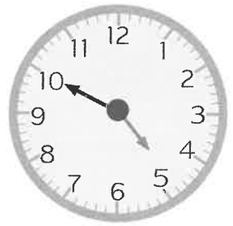

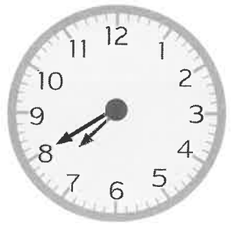

4 h 15

3 h 20

19 h 40

16 h 50

22 h 15

9 h 10

4 Dessine l'aiguille des minutes dans chaque horloge.

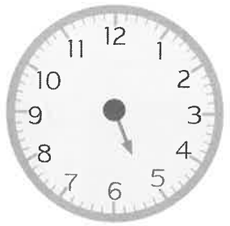

5 h 15

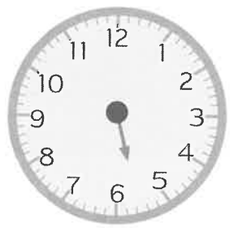

5 h 30

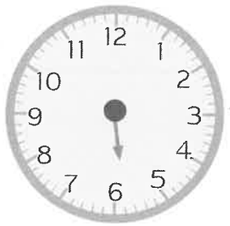

5 h 45

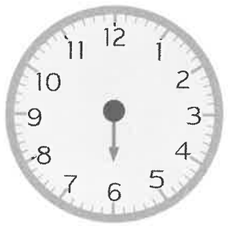

6 h 00

© La Librairie des Écoles 2017